Directions: Answer the following question(s).

## Section

1 Choose the United States flag

A.

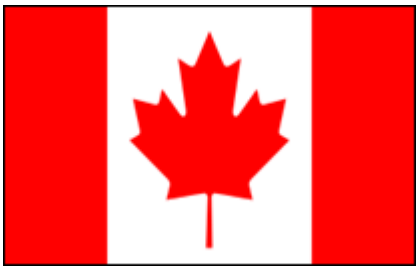

B.

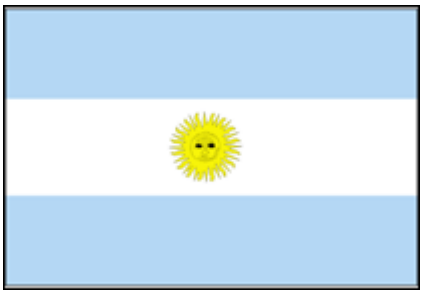

C.

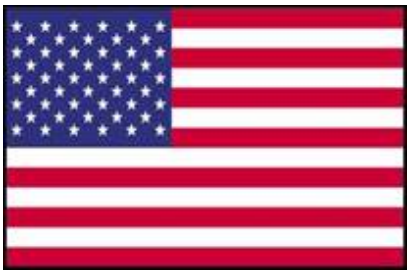

Master ID: 589166 Revision: 1
Correct: C
Standards:
SOC.K.K - C2.0.1

Directions: Answer the following question(s).

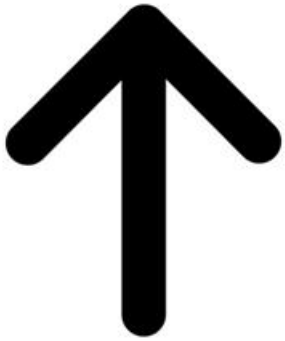

2 Does the arrow point up or down?

A. Up
B. Down

| | | | |
|---|---|---|---|
| Master ID: | 589167 Revision: | 1 | |
| Correct: | A | | |
| Standards: | | | |
| SOC.K.K - G1.0.2 | | | |

Directions: Read the passage below and answer the question(s) that follow.

## Section Instructions for questions 3 through 4

Use the picture to answer the following questions.

Locations in the Classroom

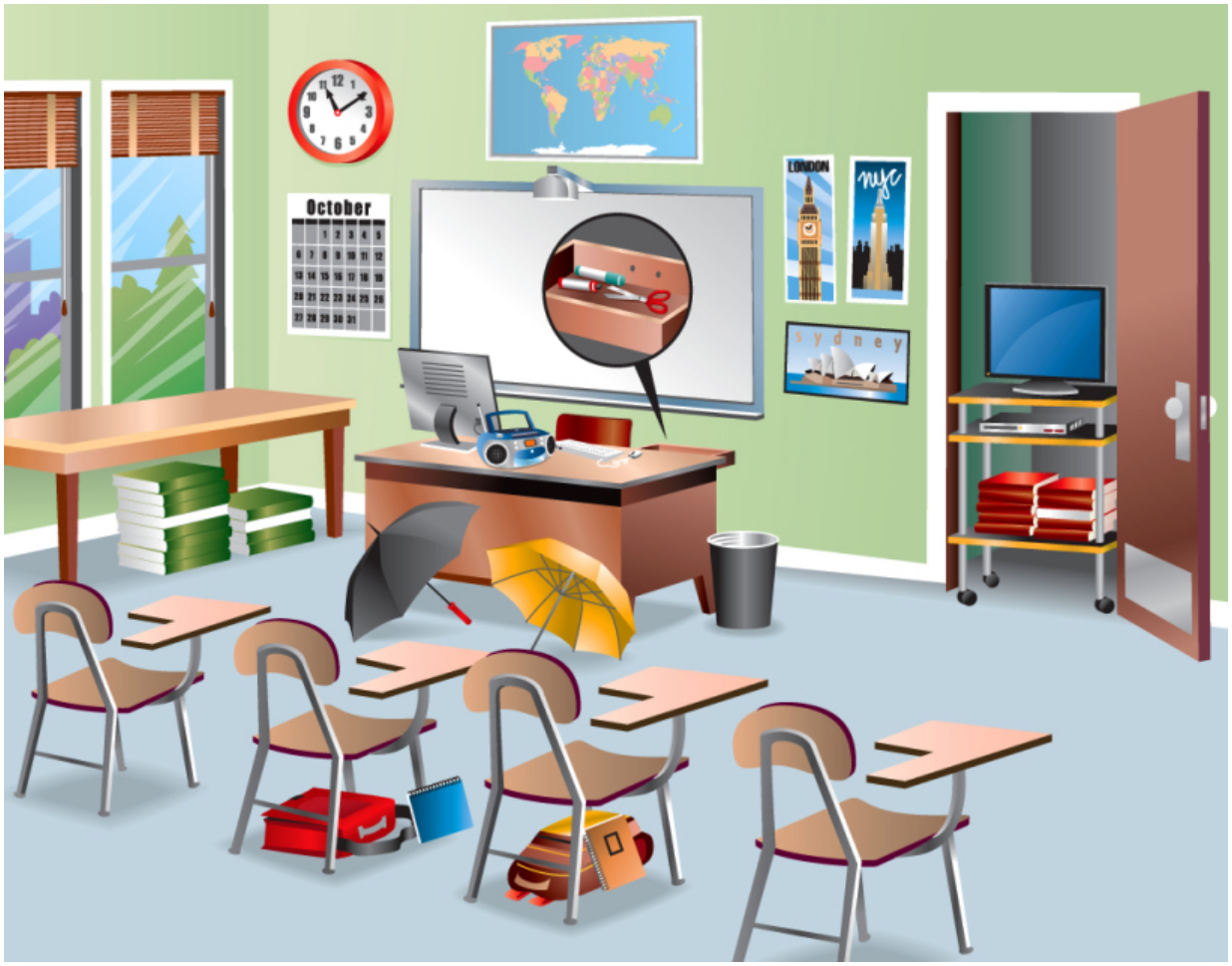


3 Which of the following is true about the location of the **scissors**?

A. They are below the garbage can.

B. They are above the map of the United States.

C. They are inside the desk.

| | | | |
|---|---|---|---|
| Master ID: | 2924496 | Revision: | 1 |
| Correct: | C | | |
| Standards: | | | |
| | SOC.K.K - G1.0.2 | | |

Directions: Answer the following question(s) relating to the passage titled "Use the picture to answer the following questions. ".

4 Which of the following is true about the location of the **clock**?

A. It is above the calendar.

B. It is below the desk.

C. It is outside of the classroom.

Master ID: 2924495 Revision: 1

Correct: A

Standards:

SOC.K.K - G1.0.2

Directions: Answer the following question(s).

5 Choose 3 items that show places.

A.

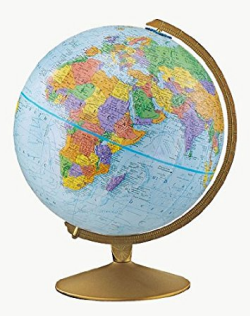

B.

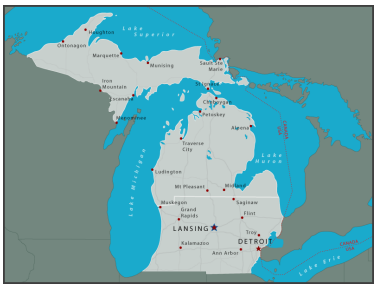


C.

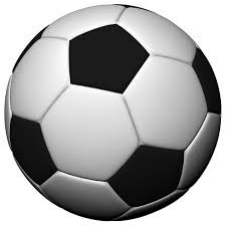

D.

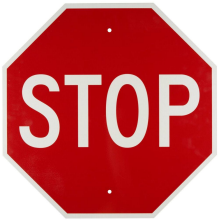


E.

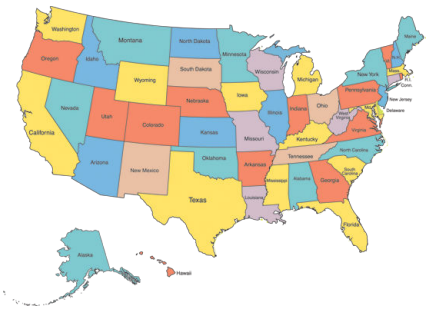

Directions: Answer the following question(s).

Master ID: 2581400 Revision: 2
Correct: ABE
Standards:
SOC.K.K - G1.0.1

Directions: Answer the following question(s).

6 Draw a picture of **a classroom**, **a playground** and **a home**. Describe at least 3 things that you might see in each place.

| A Classroom | A Playground | A Home |
|---|---|---|
| | | |

Write your answer in the space below.

Master ID: 2924501 Revision: 1
Rubric: 3 Point(s)

3 The student identifies and describes at least 3 things you would likely see in a classroom, a playground and a home.
2 The student demonstrates understanding of the concept but does not provide at least 3 things in each environment.
1 The student shows minimal understanding of the concept.
0 The student shows no understanding of the concept.

Standards:
SOC.K.K - G2.0.1

Directions: Answer the following question(s).

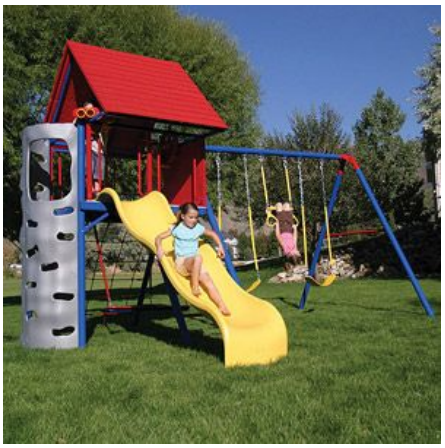

7 There are children playing on a slide and swings. What place is this?

A. a classroom
B. a lunch room
C. a playground

| | | | |
|---|---|---|---|
| Master ID: | 2581412 Revision: | 1 | |
| Correct: | C | | |
| Standards: | | | |
| SOC.K.K - G2.0.1 | | | |

Directions: Answer the following question(s).

8 The following pictures show different resources from the environment. Select one of the pictures and describe at least two ways that we use this resource.

| A Carrot | A Lake | A Tree |
|---|---|---|
| 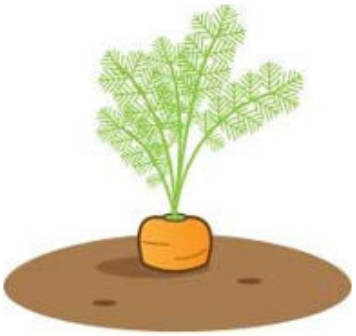 | 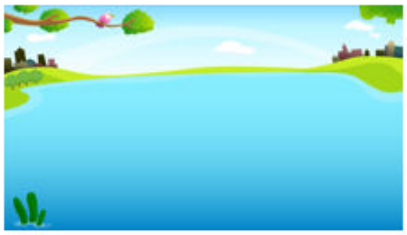 | 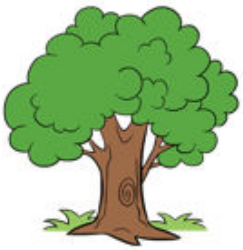 |

Write your answer in the space below.

Master ID: 2924511 Revision: 1
Rubric: 2 Point(s)

2 The student adequately describes how one of the pictures is used as a "gift from the Earth" using at least 2 examples.
1 The student shows minimal understanding of the concept.
0 The student shows no understanding of the concept.

Standards:
SOC.K.K - G5.0.1

Directions: Answer the following question(s).

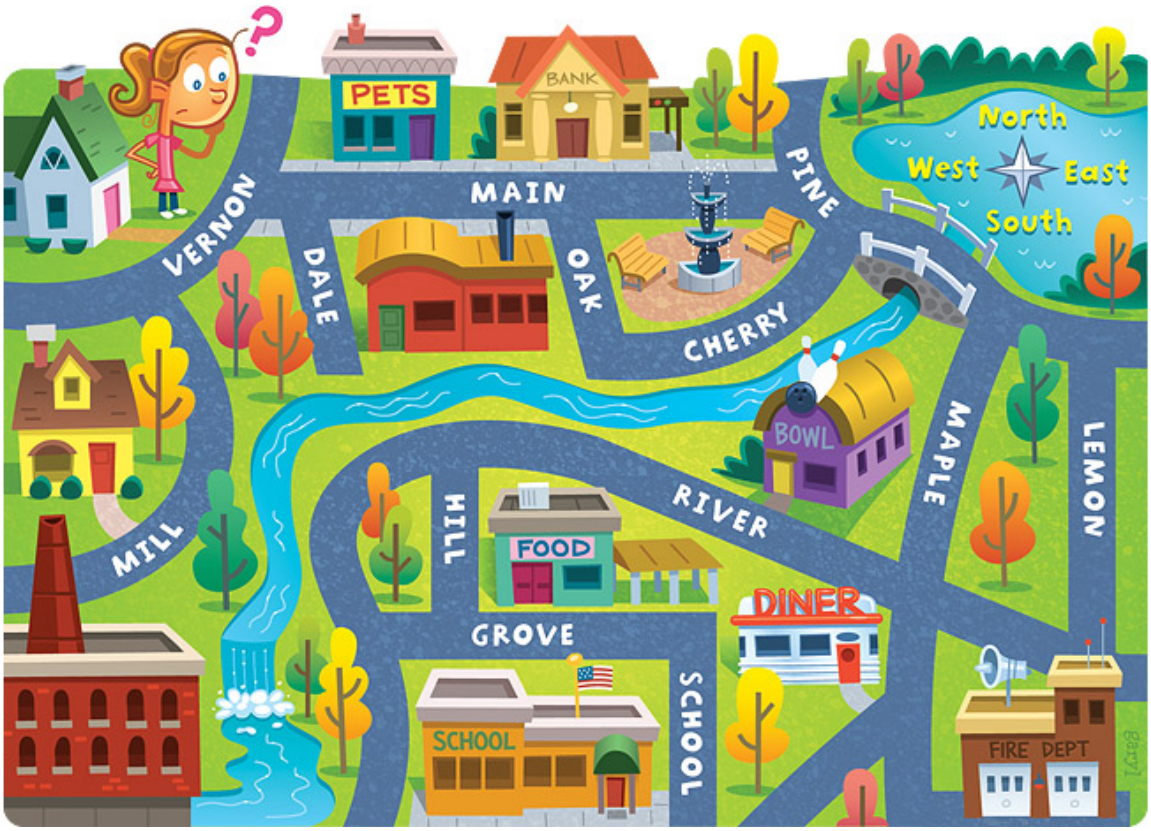

9 **Neighborhood Map**

Use this map to:

- o circle a house
- o put an X on the school
- o point to a street

Write your answer in the space below.

Directions: Answer the following question(s).

Master ID: 2581435 Revision: 2
Rubric: 3 Point(s)

3 complete all 3 tasks correctly
2 complete 2 tasks correctly
1 complete 1 task correctly
0 complete no tasks correctly

Standards:
SOC.K.K - G1.0.1