Directions: Answer the following question(s).

1 Why are some people resistant to cultural diffusion?

A. Concern that it might lead to the disappearance of some cultures
B. Fear of making choices
C. Concern that new ideas might be embraced
D. Fear that there will be a variety of food

Master ID: 1952534 Revision: 1
Correct: A
Standards:
SOC.6.6 - G4.1.1

2 Which of the following contribute to globalization? **Select all that are correct.**

A. Isolation
B. Technology
C. The Internet
D. Trade

Master ID: 1952525 Revision: 2
Correct: BCD
Standards:
SOC.6.6 - G1.3.3
SOC.6.6 - G4.2.1

3 When McDonald's expanded to India, the company could not sell the same hamburgers eaten in the United States. Many Indians are vegetarians. In addition, in Hinduism the cow is a protected animal and followers of this religion do not eat beef.

True or False. This is an example of a social barrier to cultural diffusion.

A. True
B. False

Master ID: 1952493 Revision: 2
Correct: B
Standards:
SOC.6.6 - G1.2.6

Directions: Answer the following question(s).

4 What are physical barriers to cultural diffusion?

A. deserts, oceans, mountains
B. religion, language, history of conflict
C. roads, railways, canals
D. internet, television, cell phones

Master ID: 1952172 Revision: 1
Correct: A
Standards:
SOC.6.6 - G1.3.2

5 What is a factor that contributes to the decline of the nomadic herders in Mongolia?

A. urbanization
B. mild weather
C. unemployment in mines and cities
D. traditions passed down to children

Master ID: 1952146 Revision: 1
Correct: A
Standards:
SOC.6.6 - G2.2.2

6 True or False. The United Nations has an agency (UNESCO) to promote international collaboration on culture, education and science.

A. True
B. False

Master ID: 2954909 Revision: 1
Correct: A
Standards:
SOC.6.6 - C4.3.3

Directions: Answer the following question(s).

7 Which is an example of cultural diffusion?

A.

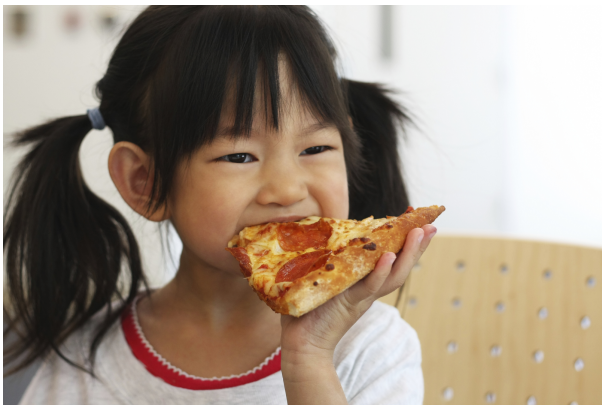

B.

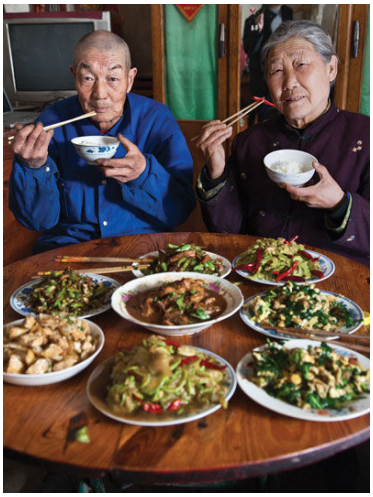

C.

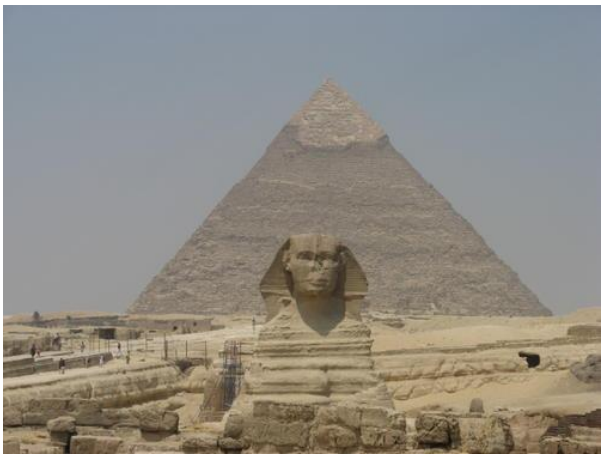

D.

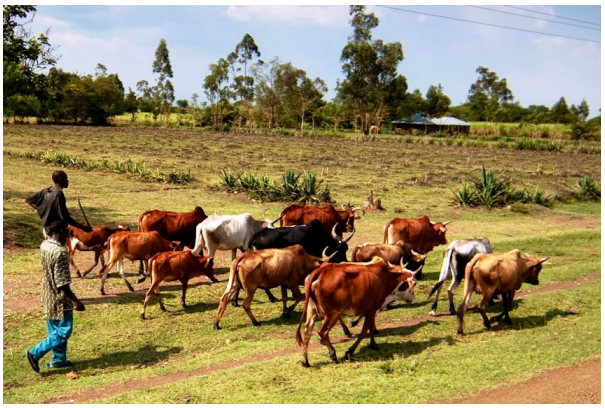

Master ID: 1952132 Revision: 6
Correct: A
Standards:
SOC.6.6 - G4.1.1

8 Which one of the following is an example of visible cultural components?

A. Beliefs
B. Values
C. Attitudes
D. Languages

Master ID: 1952127 Revision: 4
Correct: D
Standards:
SOC.6.6 - G2.2.1

Directions: Answer the following question(s).

9 Which is an adaptive cultural characteristic of nomadic herders in Mongolia?

A. A round house built to be wind resistant
B. A five story apartment building
C. A tepee
D. A rectangular cinderblock building

Master ID: 1952125 Revision: 1
Correct: A
Standards:
SOC.6.6 - G2.2.1

10 What is it called when people share an object or idea and it spreads to other cultures?

A. cultural diffusion
B. cultural elasticity
C. cultural dynamic
D. cultural resistance

Master ID: 1952141 Revision: 1
Correct: A
Standards:
SOC.6.6 - H1.4.2

11 Which example best describes rapid cultural change?

A. Someone in Japan listening to Jamaican music while eating at a McDonald's
B. Someone in Mongolia living in a Ger while eating meat stew
C. Someone in India wearing a sari while visiting a Hindu temple
D. Someone in the United States wearing Nikes while at a baseball game

Master ID: 2954898 Revision: 1
Correct: A
Standards:
SOC.6.6 - H1.4.2

Directions: Answer the following question(s).

12 Which one of the following is an example of dramatic cultural adaptation that impacts globalization on cultural diversity?

A. For an area that is hot and humid, people move to a colder climate.

B. For an area that lacks fertile farmland, food is imported.

C. For an area that is often windy and cold the common practice is to wear hats.

D. For an area that is snowy people move to a warmer climate.

Master ID: 2954971 Revision: 2
Correct: C
Standards:
SOC.6.6 - G1.2.6
SOC.6.6 - G2.2.1

Directions: Answer the following question(s).

13

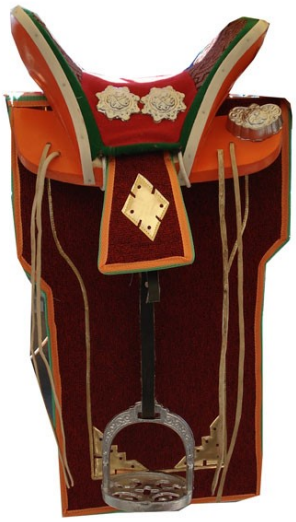

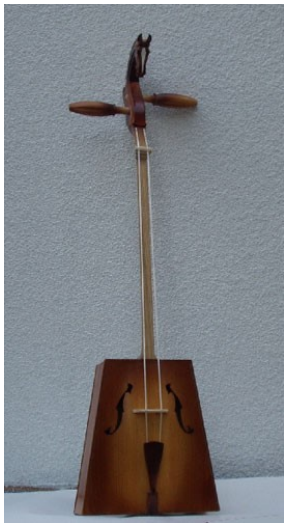

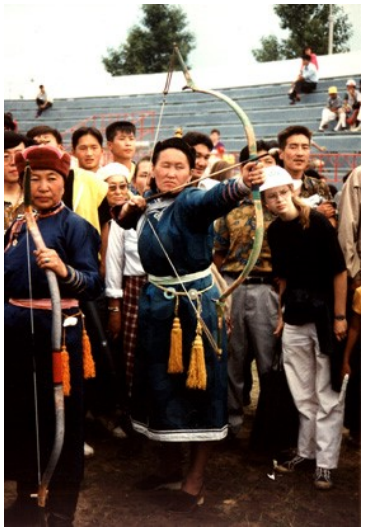

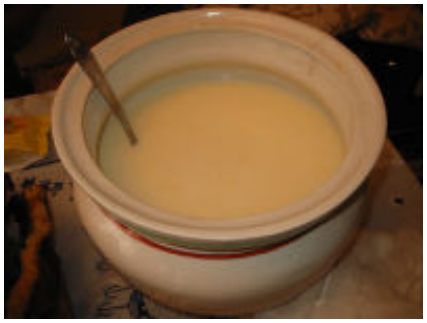

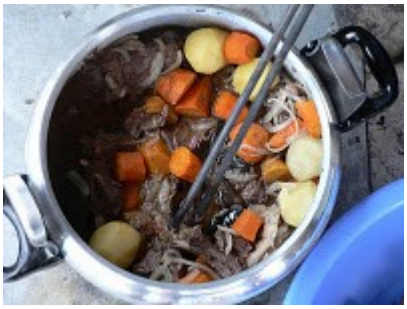

Artifacts Pictured: Bow and Arrow Used During the Nadaam Festival; Fermented Mare's Milk (Airag); Meat Stew; Saddle; and Horse Head Fiddle

Use at least three of the pictures above to explain what these artifacts reveal about the culture.

Write your answer on the lines below.

Directions: Answer the following question(s).

Master ID: 1952507 Revision: 4
Rubric: 3 Point(s)

3	The response logically explains how at least three of the pictures might contribute to the culture.
2	The response explains how 2 of the pictures might contribute to the culture.
1	The response explains how 1 of the pictures might contrbute to the culture.
0	The response is blank or unclear.

Directions: Answer the following question(s).

14

Below are 4 ways in which cultural traits can be spread to other cultures? Give an example for each.

Ways	Example
Travelers	
Traders	
Migrants	
Warriors	

Which group is likely to have the biggest influence on cultural diversity now? Why?

Write your answer on the lines below.

Directions: Answer the following question(s).

Master ID: 2954990 Revision: 2
Rubric: 3 Point(s)
3
2
1
0
Standards:
SOC.6.6 - G1.2.6
SOC.6.6 - G4.1.1

15 In your own words, explain why people accept or reject **cultural change**? Provide examples to support your claim.

Write your answer on the lines below.

Master ID: 1952163 Revision: 1
Rubric: 3 Point(s)

3 The response provides clear and accurate reasoning for why people accept or reject cultural change. At least 2 examples are provided to support the claim.
2 The response provides reasoning, but does not include examples to support the claim.
1 The response attempts to provide reasoning but is limited or seriously flawed.
0 The response is blank or shows no connection to the question.

Standards:
SOC.6.6 - H1.4.1

Directions: Answer the following question(s).

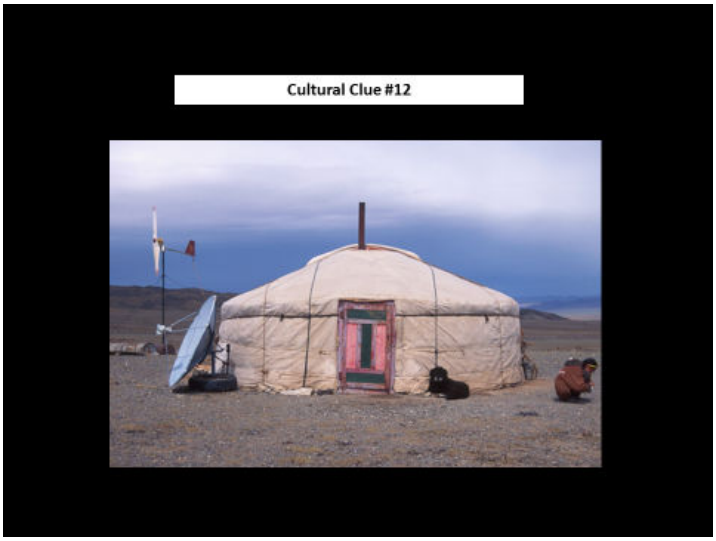

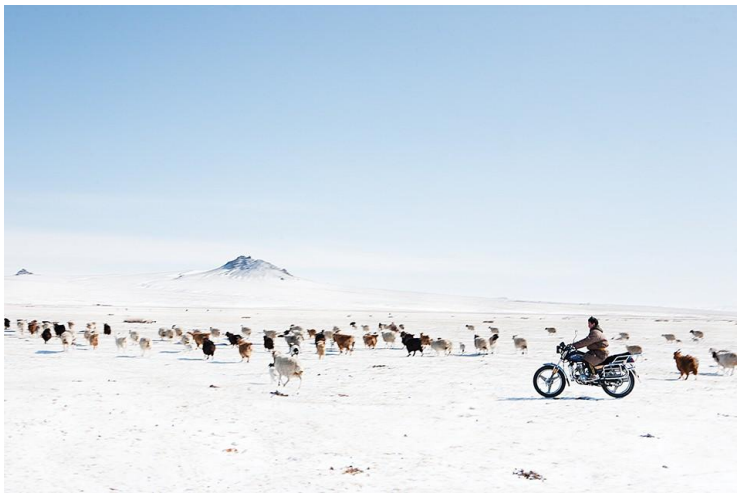

16 Use the photos below to explain how these are examples of cultural diffusion.

Write your answer on the lines below.

Directions: Answer the following question(s).

Master ID: 2954885 Revision: 2
Rubric: 3 Point(s)

3 The response accurately explains how technology can positvely or negatively affect a community and uses textual evidence for support.
2 The response shows understanding of how technology can positively or negatively affect a community but needs more development or additional textual evidence.
1 The response attempts to answer the question, but does not include support from the text.
0 The response is blank or unclear.

Standards:
SOC.6.6 - G4.1.1

Directions: Answer the following question(s).

17

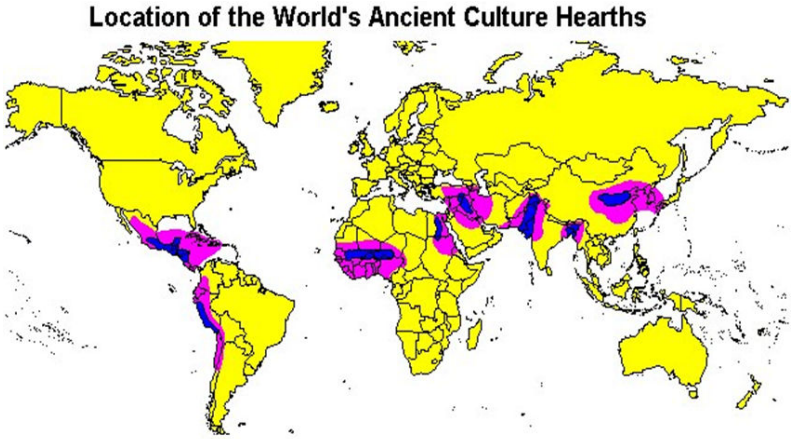

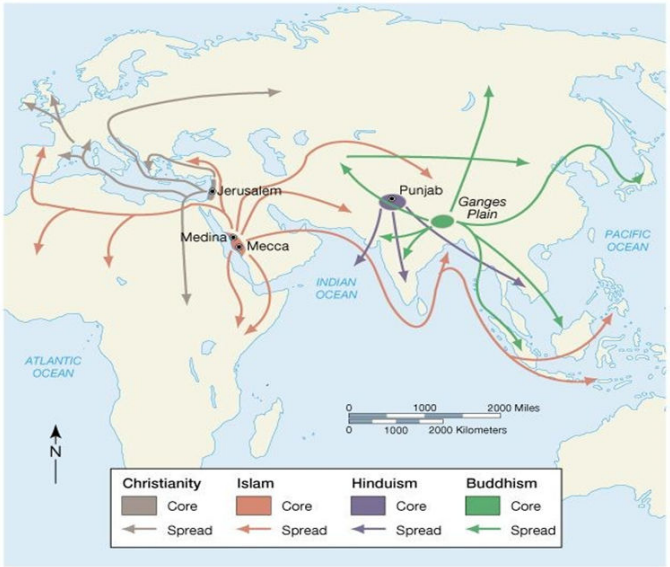

A cultural hearth is best defined as a place where cultural traits develop. Using the maps above, propose what may have happened once a religion originated in an area.

Write your answer on the lines below.

Directions: Answer the following question(s).

Master ID: 2954974 Revision: 1
Rubric: 2 Point(s)

2 Answer accurately depicts what would happen after a religion originates in a specific area. Response shows examples and knowledge from the Unit.
1 Answer somewhat depicts what would happen after a religion originates in a specific area. Response shows at least one example and some knowledge from the Unit.
0 No response or evidence is given.

Standards:
SOC.6.6 - H1.4.1
SOC.6.6 - G1.2.6

Directions: Answer the following question(s).

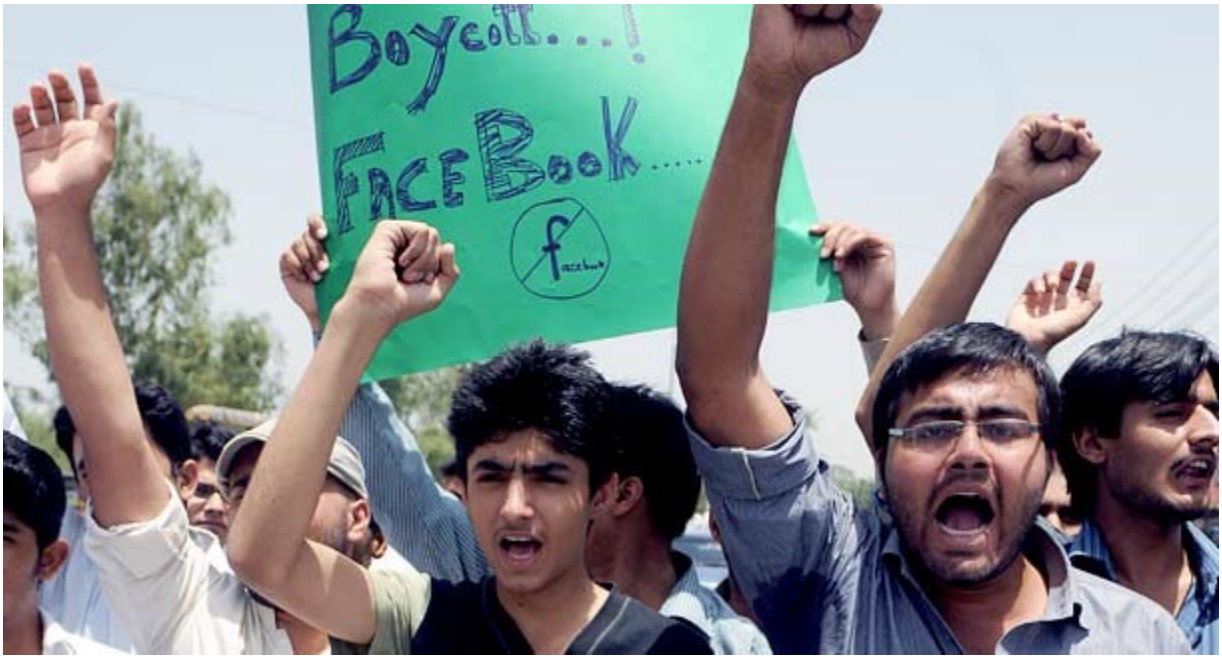

18 Pakistani students held a rally against the Facebook page called “Everybody Draw Mohammed Day!”. A Pakistani court ordered the government to block the popular social networking site because the page encouraged users to submit images of Islam’s Prophet Mohammed. Because the Islamic religion prohibits the depiction of Mohammed, protests occurred in Pakistan and other Muslim countries.

Based on this scenario, explain how technology can positively or negatively affect a community. Use evidence from the text to support your answer.

Write your answer on the lines below.

Directions: Answer the following question(s).

Master ID: 1952473 Revision: 2
Rubric: 3 Point(s)

3 The response accurately explains how technology can positvely or negatively affect a community and uses textual evidence for support.
2 The response shows understanding of how technology can positively or negatively affect a community but needs more development or additional textual evidence.
1 The response attempts to answer the question, but does not include support from the text.
0 The response is blank or unclear.

Standards:
SOC.6.6 - G2.2.2
SOC.6.6 - G4.2.1

19 How does a folktale or myth portray a culture's beliefs or values? What do proverbs tell you about a culture's beliefs?

Write your answer on the lines below.

Master ID: 2954916 Revision: 3
Rubric: 2 Point(s)

2 The response accurately describes how an image is valued through a folktale/myth that explains a culture's beliefs. The proverbs relay words of wisdom within a culture.
1 The response shows understanding of how an image is valued through a folktale/myth can positively or negatively affect a culture's beliefs, with mentioning of proverbs for support but needs some more development or additional text evidence for richer support.
0 No response or evidence is given. Response is unclear and/or off topic.

Standards:
SOC.6.6 - G2.2.1

Stop: You have finished the assessment.