Directions: Answer the following question(s).

1 Why are some people resistant to cultural diffusion?

A. Concern that it might lead to the disappearance of some cultures
B. Fear of making choices
C. Concern that new ideas might be embraced
D. Fear that there will be a variety of food

2 Which of the following contribute to globalization? **Select all that are correct.**

A. Isolation
B. Technology
C. The Internet
D. Trade

3 When McDonald's expanded to India, the company could not sell the same hamburgers eaten in the United States. Many Indians are vegetarians. In addition, in Hinduism the cow is a protected animal and followers of this religion do not eat beef.

True or False. This is an example of a social barrier to cultural diffusion.

A. True
B. False

4 What are physical barriers to cultural diffusion?

A. deserts, oceans, mountains
B. religion, language, history of conflict
C. roads, railways, canals
D. internet, television, cell phones

5 What is a factor that contributes to the decline of the nomadic herders in Mongolia?

A. urbanization
B. mild weather
C. unemployment in mines and cities
D. traditions passed down to children

6 True or False. The United Nations has an agency (UNESCO) to promote international collaboration on culture, education and science.

A. True
B. False

Directions: Answer the following question(s).

7 Which is an example of cultural diffusion?

A.

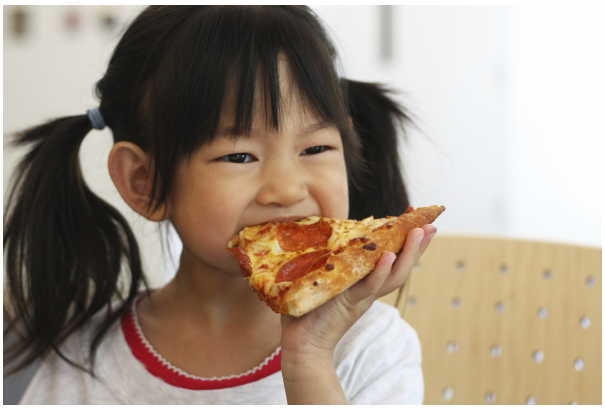

B.

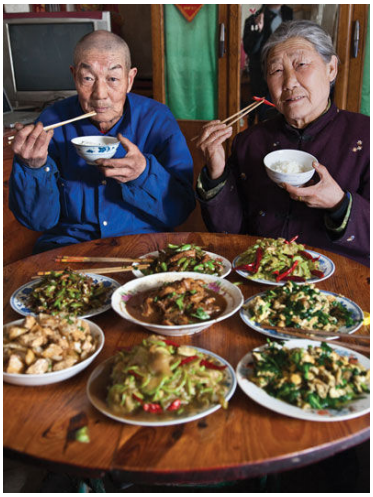

C.

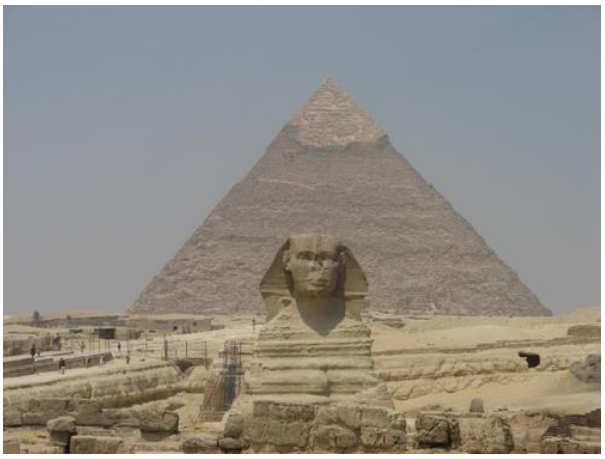

D.

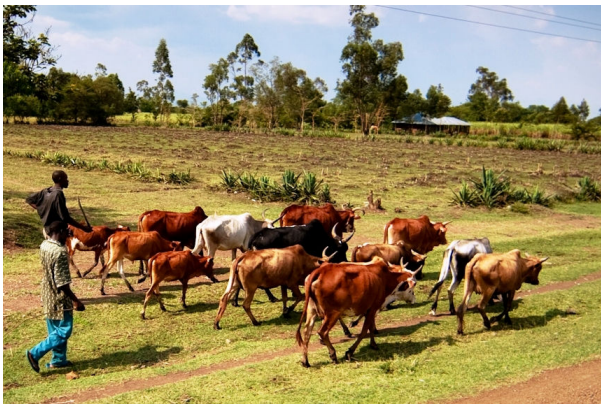

8 Which one of the following is an example of visible cultural components?

A. Beliefs
B. Values
C. Attitudes
D. Languages

9 Which is an adaptive cultural characteristic of nomadic herders in Mongolia?

A. A round house built to be wind resistant
B. A five story apartment building
C. A tepee
D. A rectangular cinderblock building

Directions: Answer the following question(s).

10 What is it called when people share an object or idea and it spreads to other cultures?

A. cultural diffusion
B. cultural elasticity
C. cultural dynamic
D. cultural resistance

11 Which example best describes rapid cultural change?

A. Someone in Japan listening to Jamaican music while eating at a McDonald's
B. Someone in Mongolia living in a Ger while eating meat stew
C. Someone in India wearing a sari while visiting a Hindu temple
D. Someone in the United States wearing Nikes while at a baseball game

12 Which one of the following is an example of dramatic cultural adaptation that impacts globalization on cultural diversity?

A. For an area that is hot and humid, people move to a colder climate.
B. For an area that lacks fertile farmland, food is imported.
C. For an area that is often windy and cold the common practice is to wear hats.
D. For an area that is snowy people move to a warmer climate.

Directions: Answer the following question(s).

13

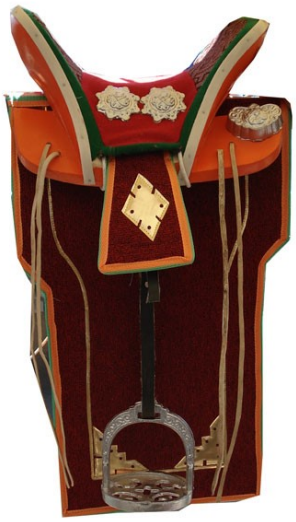

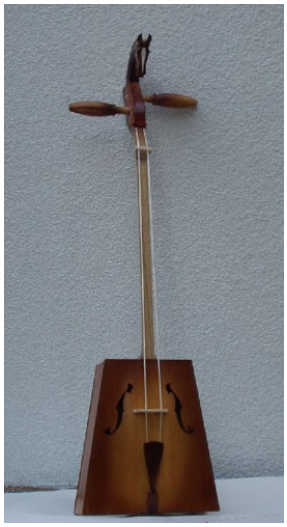

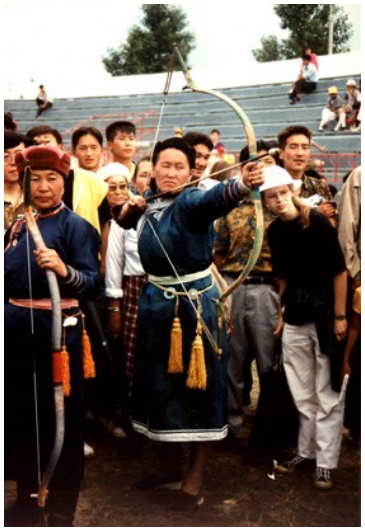

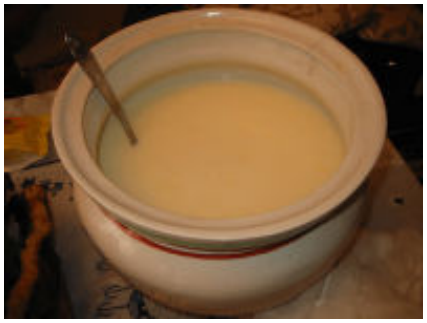

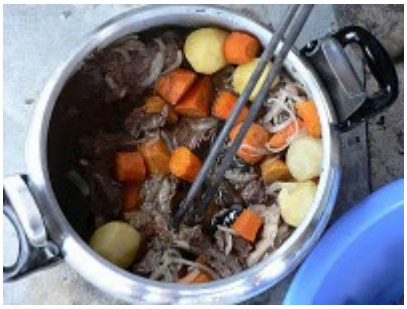

Artifacts Pictured: Bow and Arrow Used During the Nadaam Festival; Fermented Mare's Milk (Airag); Meat Stew; Saddle; and Horse Head Fiddle

Use at least three of the pictures above to explain what these artifacts reveal about the culture.

Write your answer on the lines below.

Directions: Answer the following question(s).

Directions: Answer the following question(s).

14

Below are 4 ways in which cultural traits can be spread to other cultures? Give an example for each.

Ways	Example
Travelers	
Traders	
Migrants	
Warriors	

Which group is likely to have the biggest influence on cultural diversity now? Why?

Write your answer on the lines below.

Directions: Answer the following question(s).

15 In your own words, explain why people accept or reject **cultural change**? Provide examples to support your claim.

Write your answer on the lines below.

Directions: Answer the following question(s).

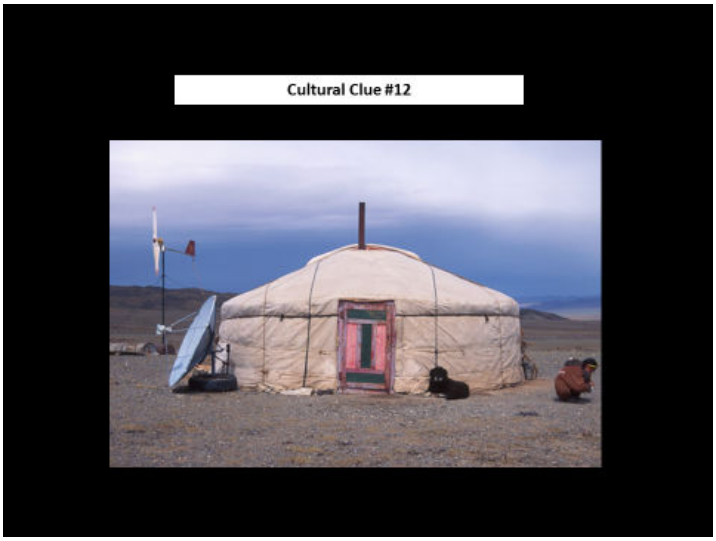

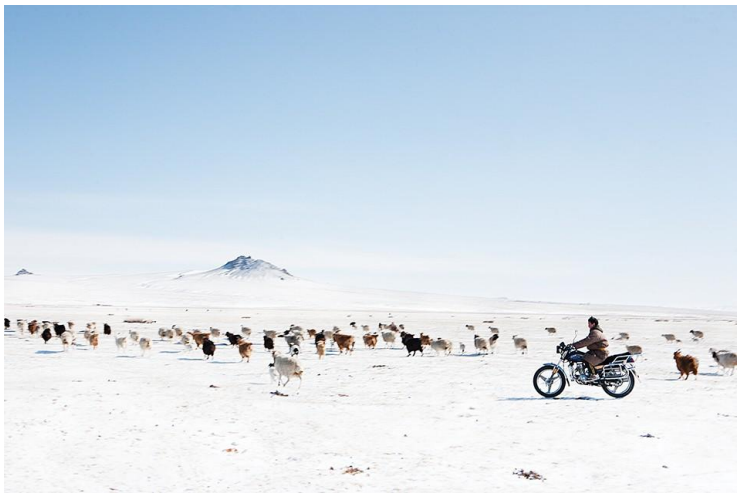

16 Use the photos below to explain how these are examples of cultural diffusion.

Write your answer on the lines below.

Directions: Answer the following question(s).

Directions: Answer the following question(s).

17

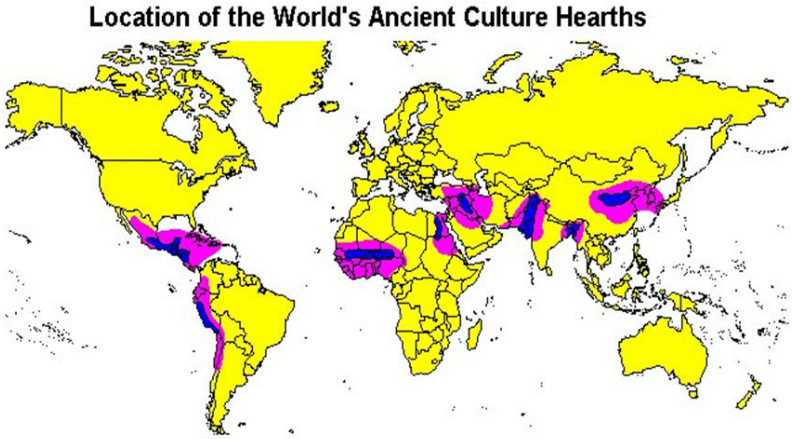

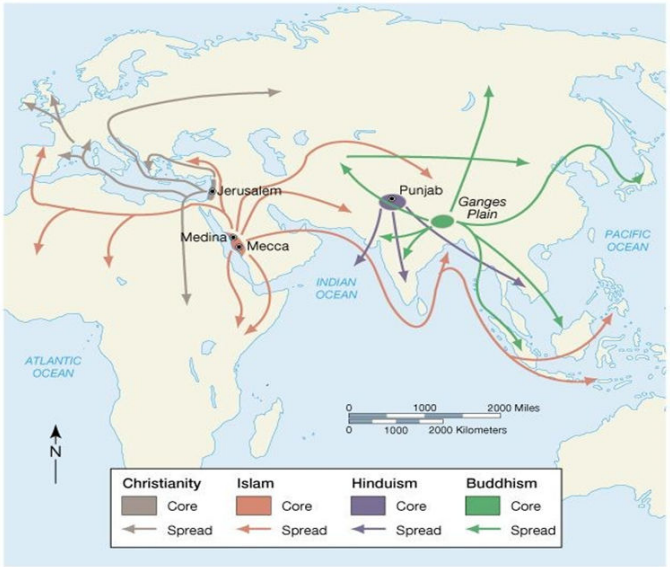

A cultural hearth is best defined as a place where cultural traits develop. Using the maps above, propose what may have happened once a religion originated in an area.

Write your answer on the lines below.

_____

_____

_____

_____

Directions: Answer the following question(s).

Directions: Answer the following question(s).

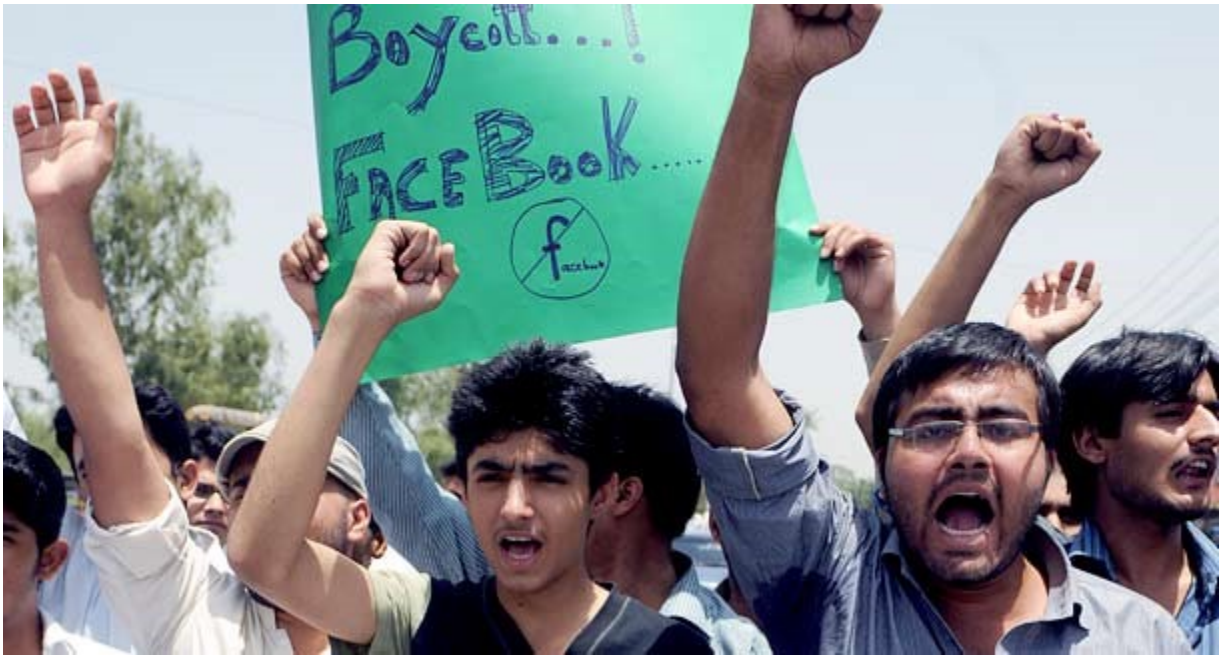

18 Pakistani students held a rally against the Facebook page called “Everybody Draw Mohammed Day!”. A Pakistani court ordered the government to block the popular social networking site because the page encouraged users to submit images of Islam’s Prophet Mohammed. Because the Islamic religion prohibits the depiction of Mohammed, protests occurred in Pakistan and other Muslim countries.

Based on this scenario, explain how technology can positively or negatively affect a community. Use evidence from the text to support your answer.

Write your answer on the lines below.

Directions: Answer the following question(s).

19 How does a folktale or myth portray a culture's beliefs or values? What do proverbs tell you about a culture's beliefs?

Write your answer on the lines below.

Stop: You have finished the assessment.