Name _____

Pattern Block Triangles

1. How many different ways can you fill a triangle using pattern blocks?
2. Record each way you find.
3. Name how many of each shape you used to fill each large triangle.

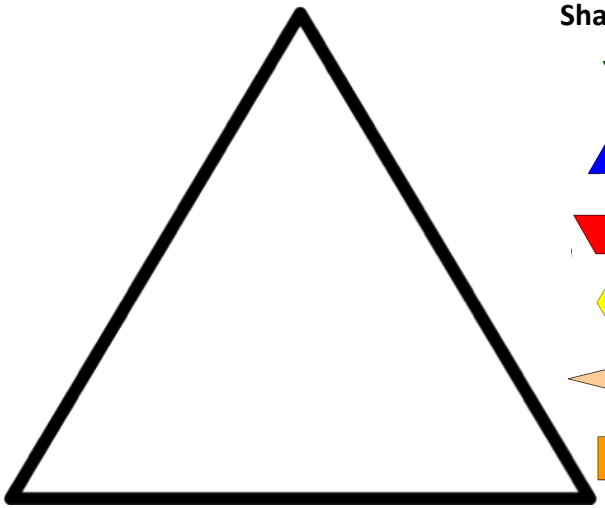

Shapes I used:

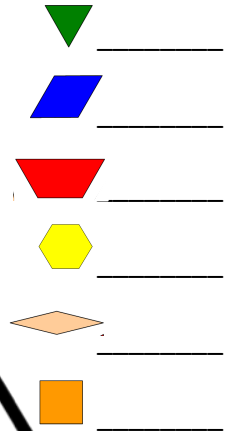

_____
_____
_____
_____
_____
_____

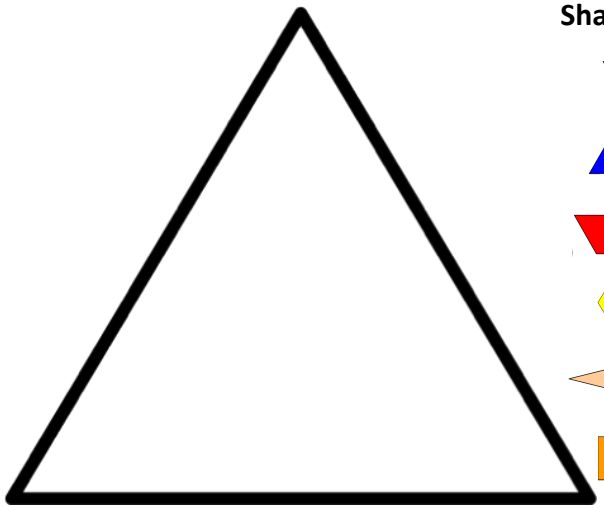

Shapes I used:

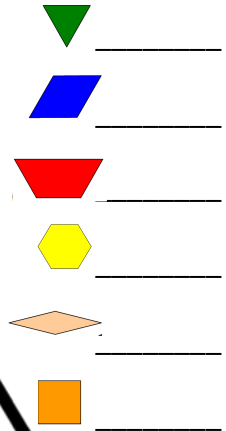

_____
_____
_____
_____
_____
_____

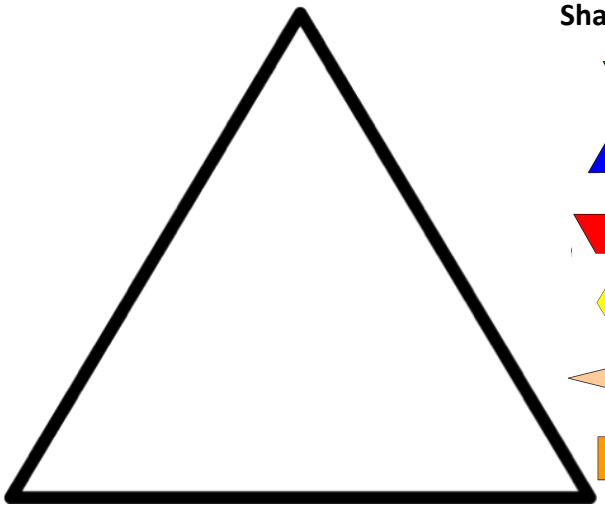

Shapes I used:

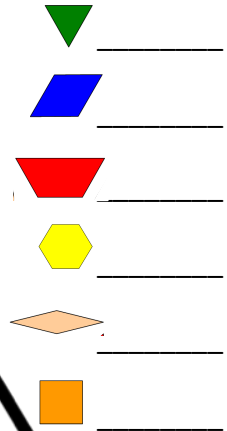

_____
_____
_____
_____
_____
_____

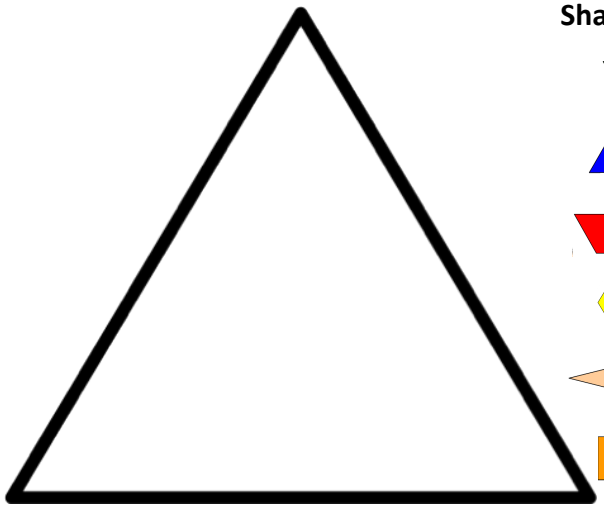

Shapes I used:

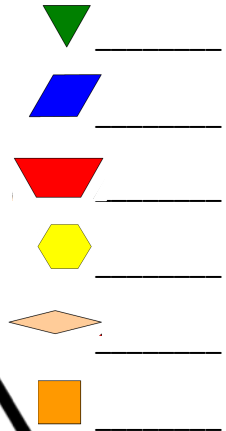

_____
_____
_____
_____
_____
_____